Maths - 07/06/2018

This week in Maths we have been looking at money. Look at the amount and draw two different ways to make the amount. An example as been done for you.

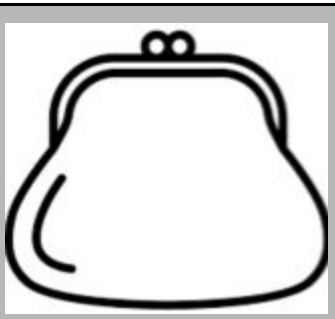	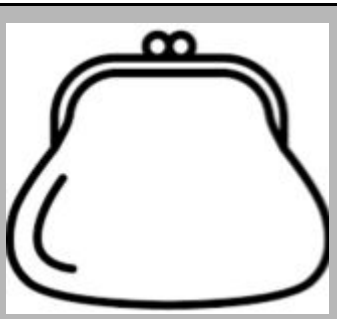
45p	

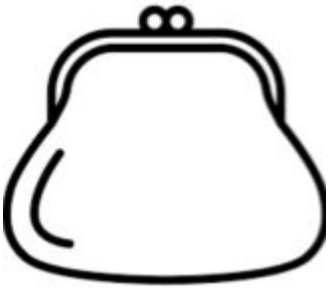	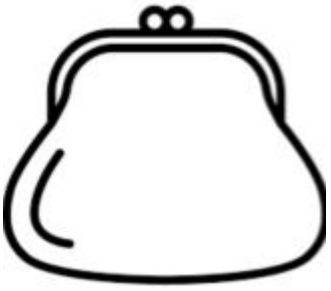
77p	

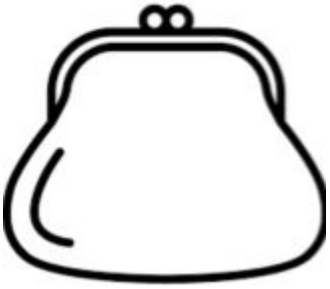	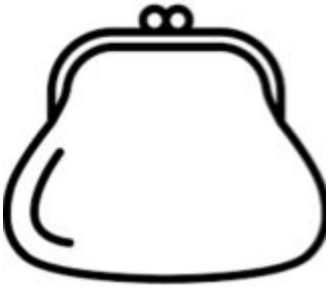
96p	

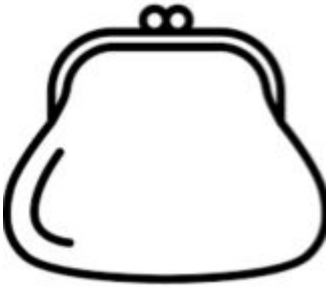	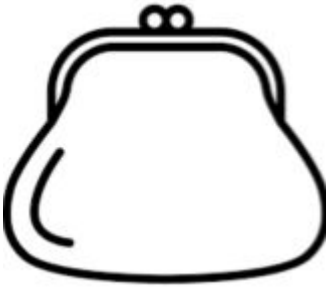
£1.12p	