Half Hours – Draw the hands (words) 1

Name: **Date:**

- Draw the missing hands on each clock.

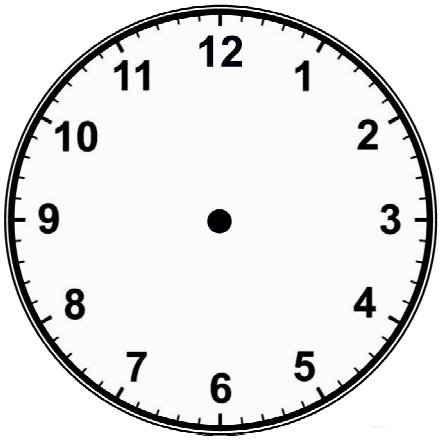	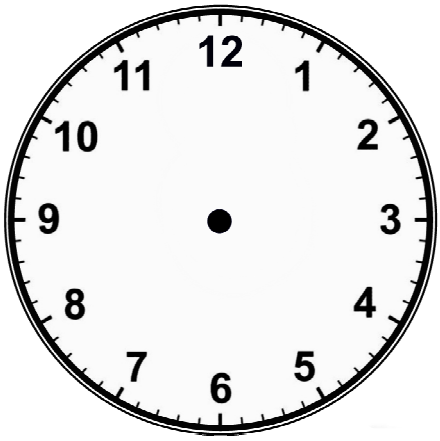	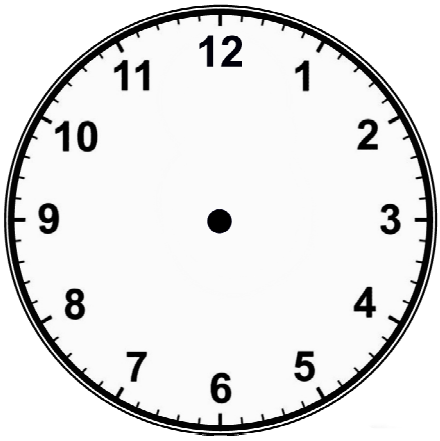
half past 7	half past 10	half past 1
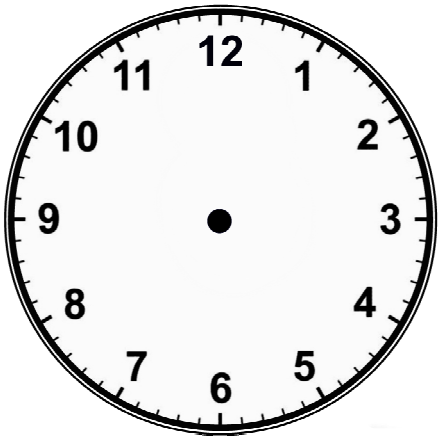	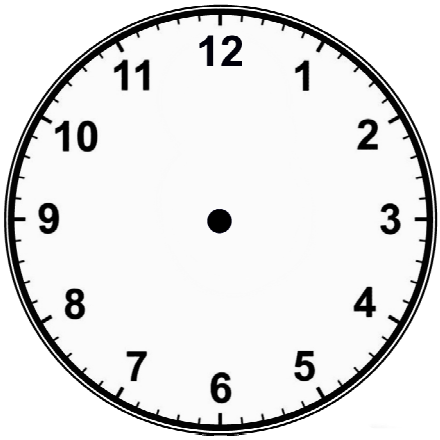	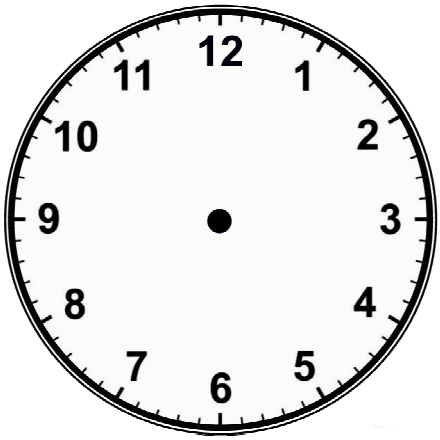
half past 9	5 o'clock	10 o'clock
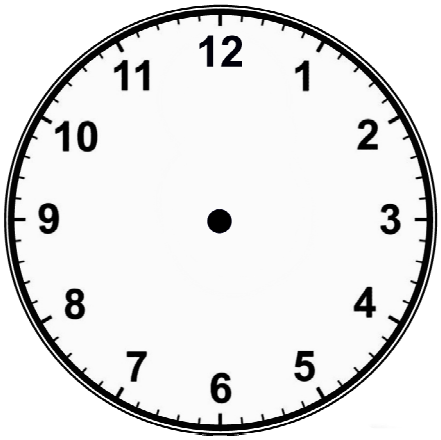	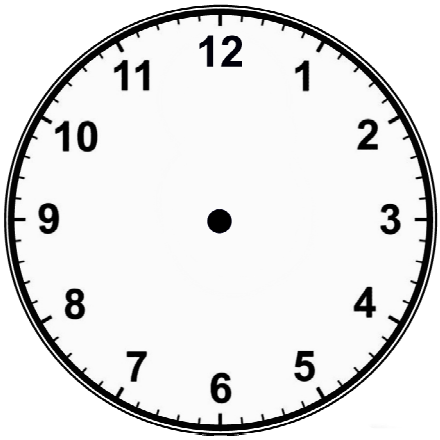	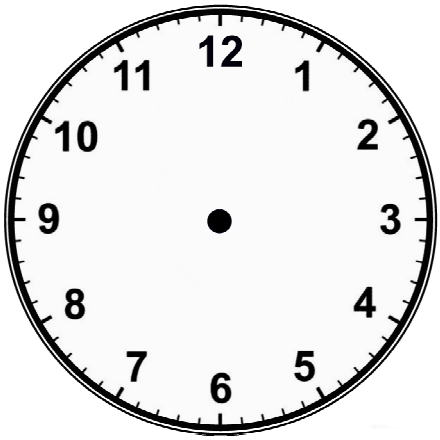
half past 8	half past 2	11 o'clock

© www.snappymaths.com For non-commercial, educational use only.